TOPIC 7-3: INDIRECT MEASUREMENT

Similar triangles can be used in ***INDIRECT MEASUREMENT***.
Just be careful when you set them up!!!

EXAMPLE 1

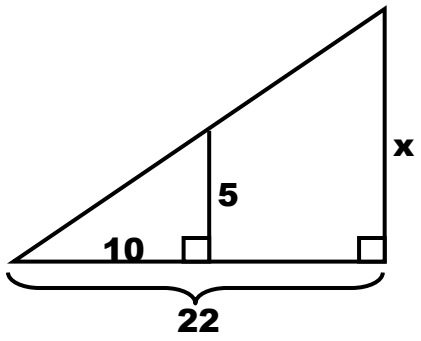

Find the value of 'x'.

EXAMPLE 2

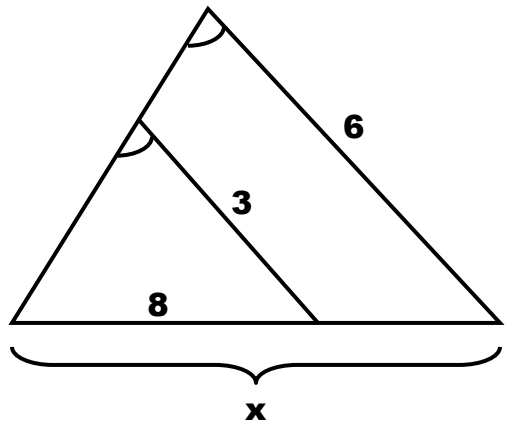

Find the value of 'x'.

EXAMPLE 3

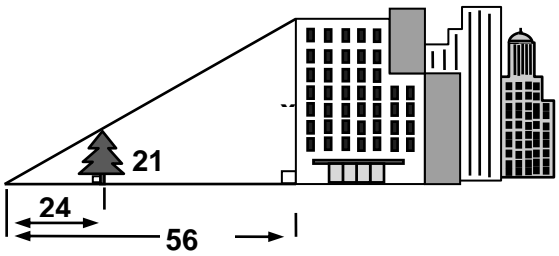

Solve for 'x'.

EXAMPLE 4

Each time Old Faithful in Yellowstone National Park erupts, rangers can estimate the height of the geyser by comparing it to the height of a tree. First the rangers locate a tree of the same height. The shadow of the tree is 93 ft at the same time that the shadow of a 6 ft ranger is 4 ft. Find the height of the tree to the nearest foot.